Week 14, Day 5
Telling the time

Each day covers one maths topic. It should take you about 1 hour or just a little more.

1.

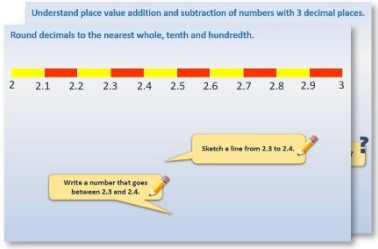

Start by reading through the **Learning Reminders**.

   It might also be helpful to watch this short video on Introducing Time in the Early Years from Prof. Ruth Merttens.

2.

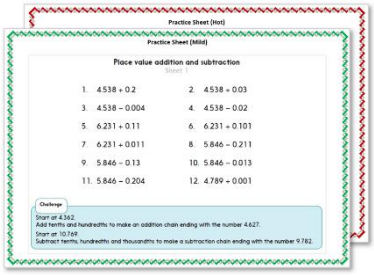

Tackle the questions on the **Practice Sheet**.
   There might be a choice of either Mild (easier) or Hot (harder)!
   Check the answers.

3.

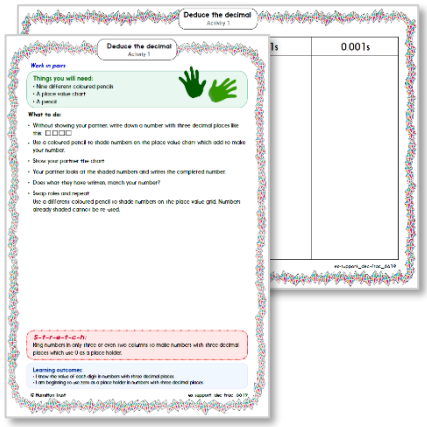

Finding it tricky? That's OK… have a go with a grown-up at **A Bit Stuck?**

---

4. Think you've cracked it? Whizzed through the Practice Sheets?
   Have a go at the **Investigation**…

© Hamilton Trust. Explore more Hamilton Trust Learning Materials at https://wrht.org.uk/hamilton

Learning Reminders

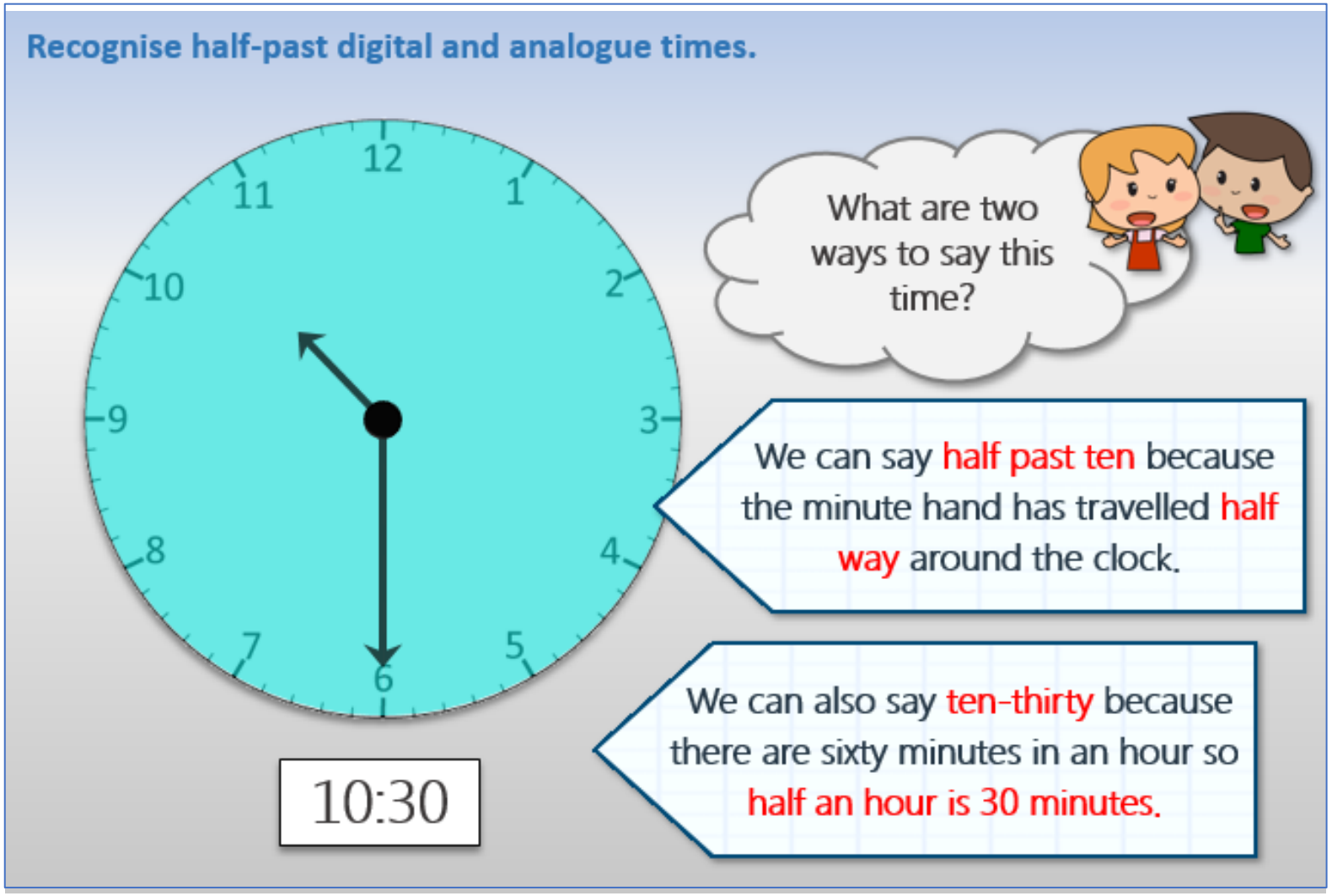

© Hamilton Trust. Explore more Hamilton Trust Learning Materials at https://wrht.org.uk/hamilton

Learning Reminders

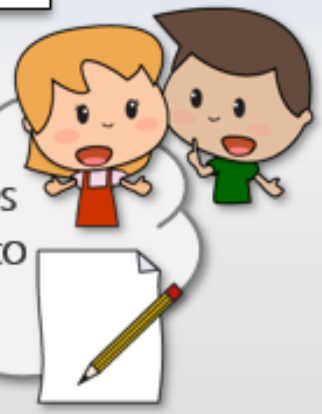

Order times from earliest to latest.

2:30 | 5:30 | 6:30 | 3:30 | 4:30

All these times are after midday and before 7pm.

Order these times from the earliest to the latest.

2:30 | 3:30 | 4:30 | 5:30 | 6:30

© Hamilton Trust. Explore more Hamilton Trust Learning Materials at https://wrht.org.uk/hamilton

Practice Sheet Mild
TV shows

Draw hands to show the start of these TV shows.

Phineas and Ferb 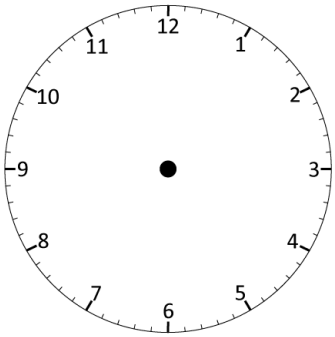 Half past 3	Curious George 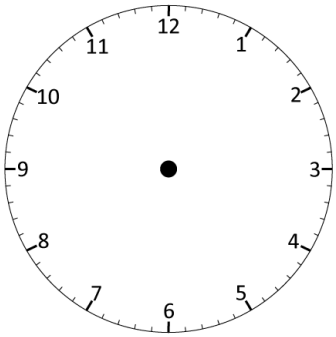 Half past 5
Ben 10 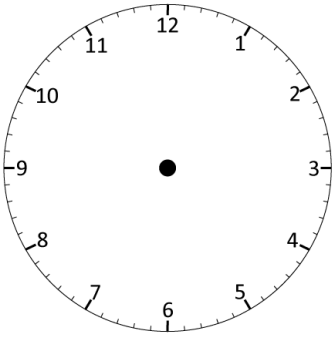 4 o'clock	Mr Maker 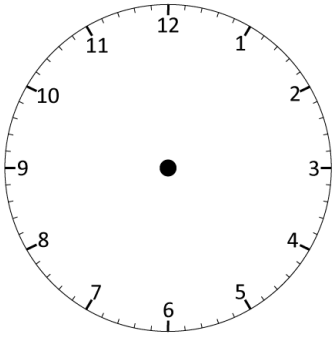 Half past 6
GiggleBiz 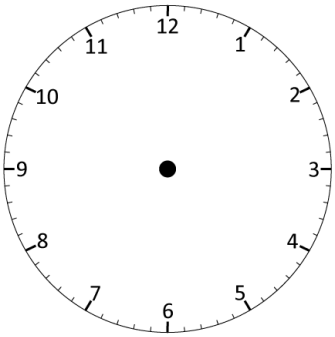 2 o'clock	Sofia the First 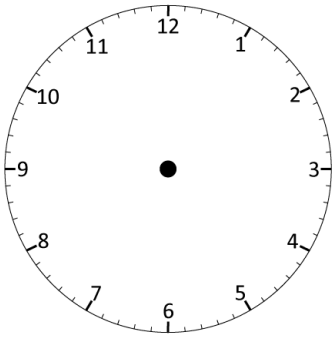 Half past 1

Challenge

Now order the programmes from earliest to latest.

© Hamilton Trust. Explore more Hamilton Trust Learning Materials at https://wrht.org.uk/hamilton

Practice Sheet Hot

Tuesday times

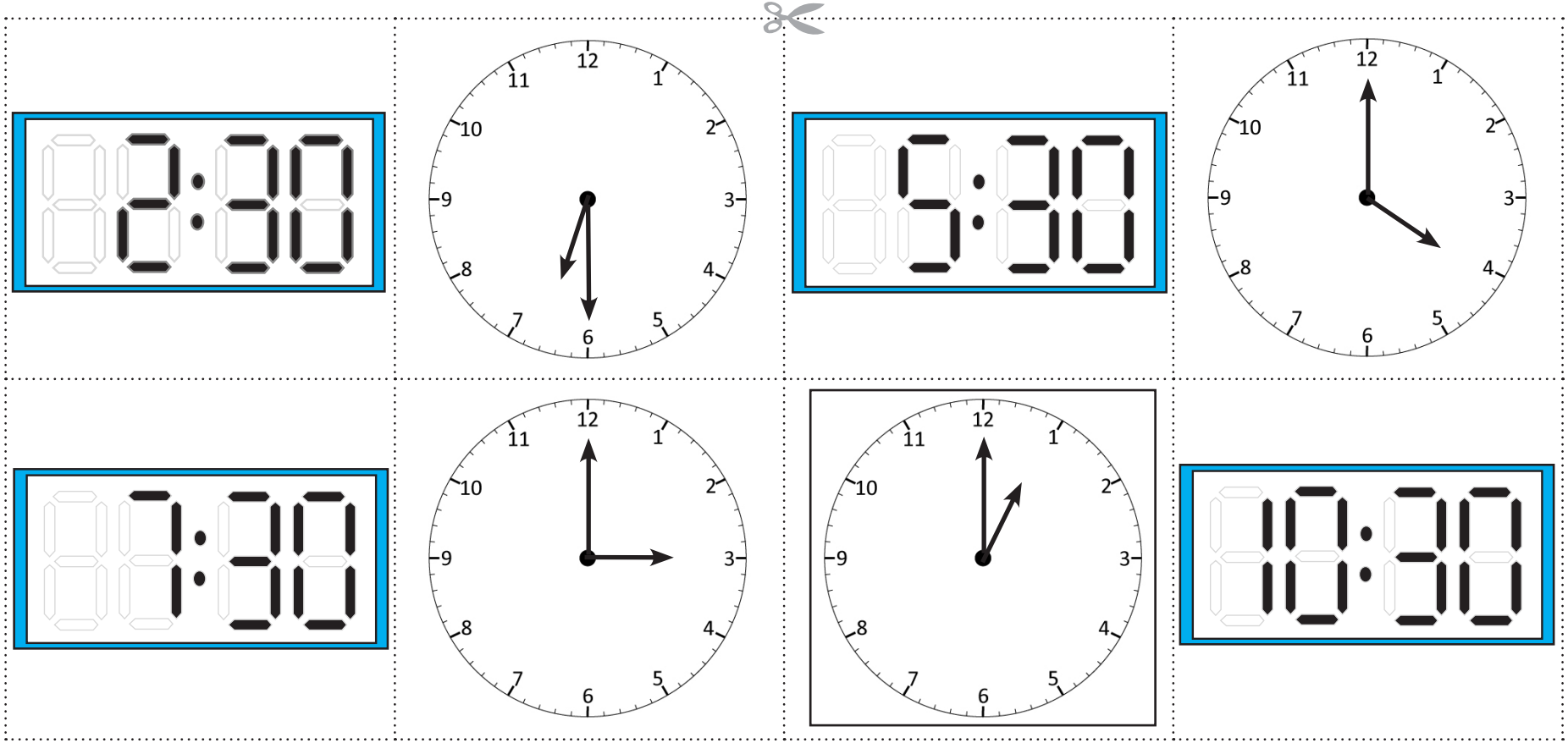

Cut out the cards, showing times after lunch. Order them earliest to latest.
Stick them in your book, then draw a picture to show what you would be doing at that time on a Tuesday.

Challenge

Write at least five pairs of half-past times with two hours between them.

© Hamilton Trust. Explore more Hamilton Trust Learning Materials at https://wrht.org.uk/hamilton

Practice Sheets Answers

TV shows (mild)

Phineas and Ferb 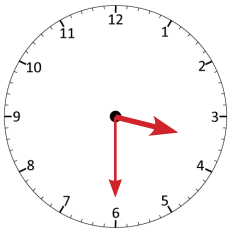 Half past 3	Curious George 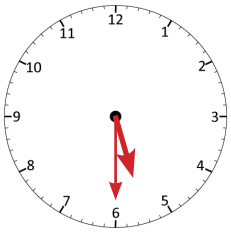 Half past 5
Ben 10 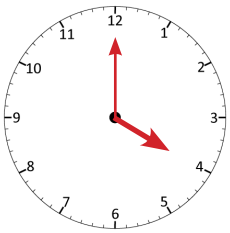 4 o'clock	Mr Maker 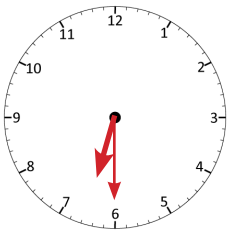 Half past 6
GiggleBiz 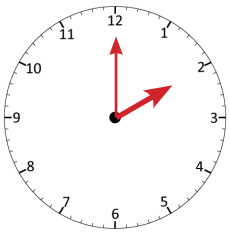 2 o'clock	Sofia the First 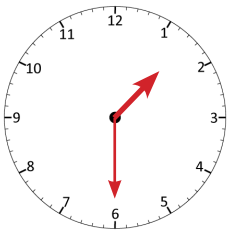 Half past 1

Challenge

In order earliest to latest....

Sofia the First (1.30)
GiggleBiz (2.00)
Phineas and Ferb (3,30)
Ben 10 (4.00)
Curious George (5.30)
Mr Maker (6.30)

Tuesday times (hot)

Times in order earliest to latest and example of activity undertaken at that time:

1.00	Lunch time
2.30	PE
3.00	Home time
4.00	Swimming club
5.30	Tea time
6.30	Bath time
7.30	Bed time
10.30	Fast asleep

© Hamilton Trust. Explore more Hamilton Trust Learning Materials at https://wrht.org.uk/hamilton

A Bit Stuck?

TV times

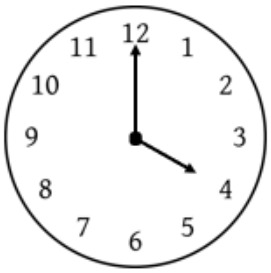

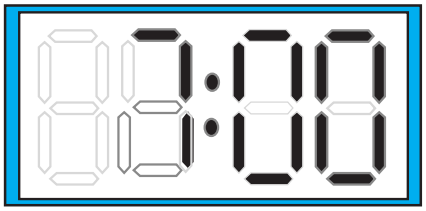

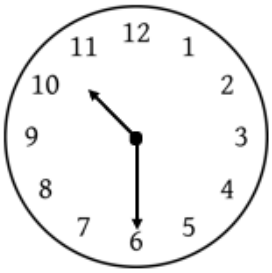

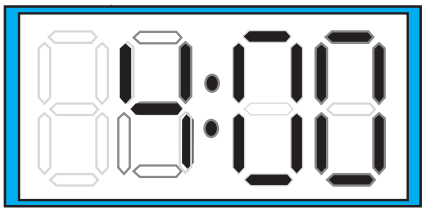

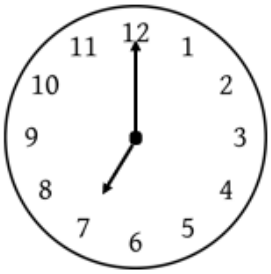

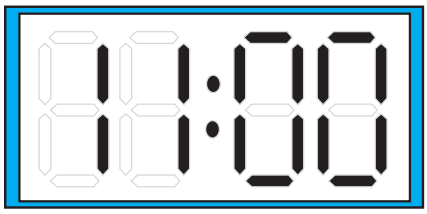

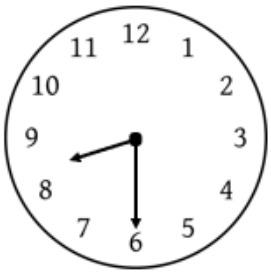

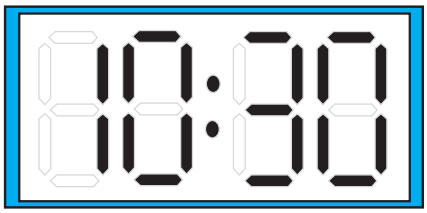

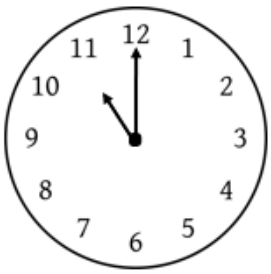

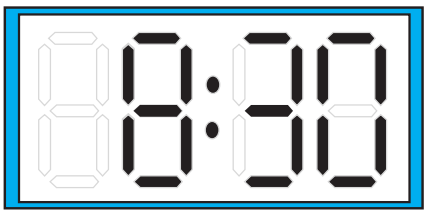

Draw lines between matching times.

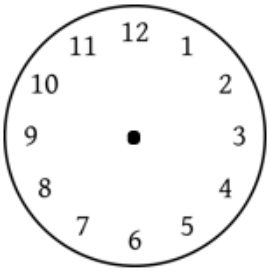

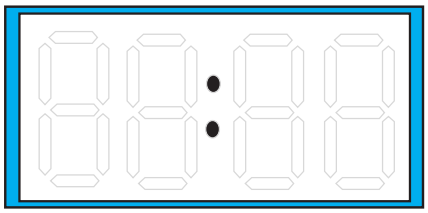

Challenge

Draw your own clock face and matching digital time.

© Hamilton Trust. Explore more Hamilton Trust Learning Materials at https://wrht.org.uk/hamilton

A Bit Stuck?

Answers

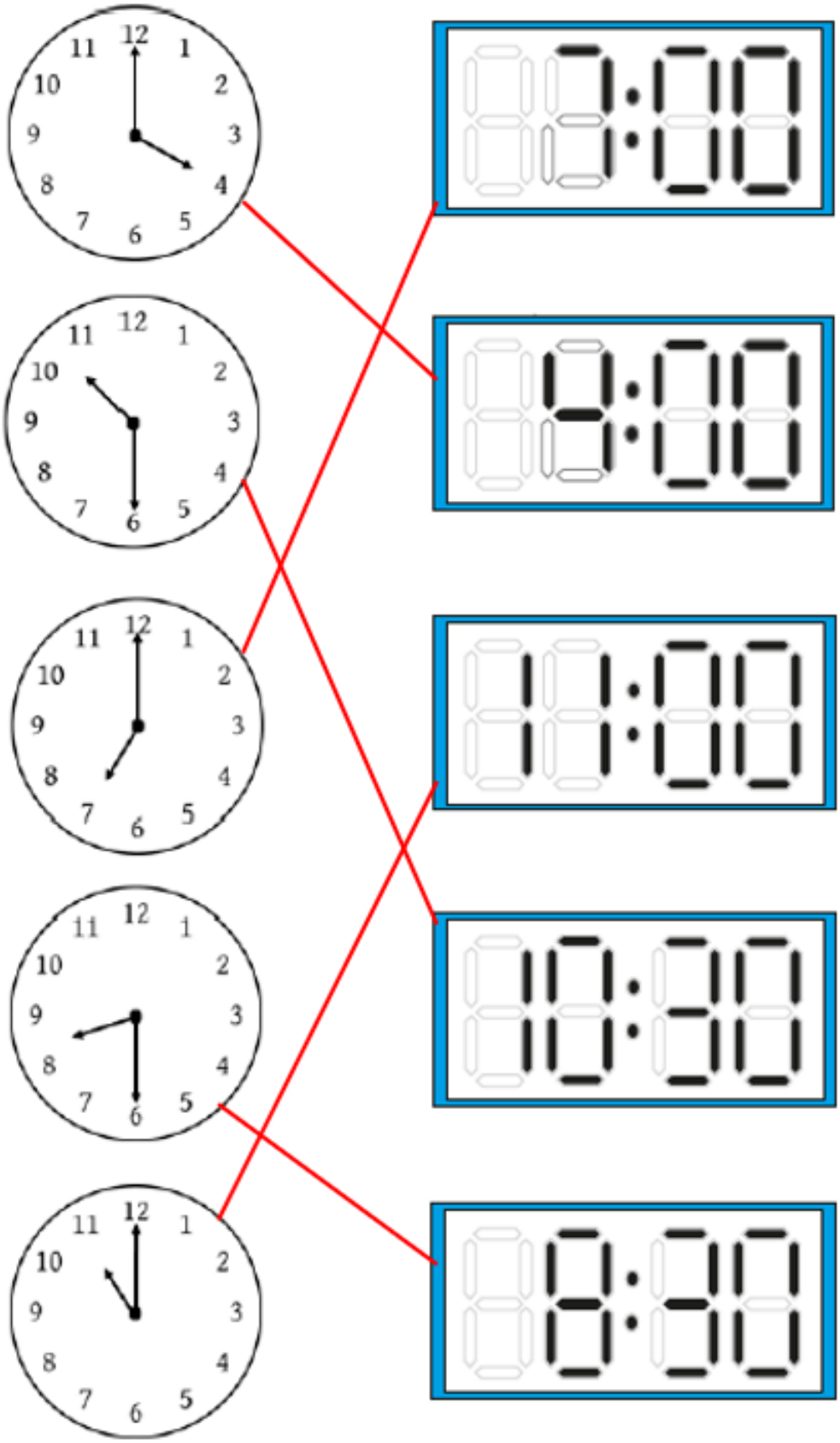

© Hamilton Trust. Explore more Hamilton Trust Learning Materials at https://wrht.org.uk/hamilton

Investigation
Time challenge

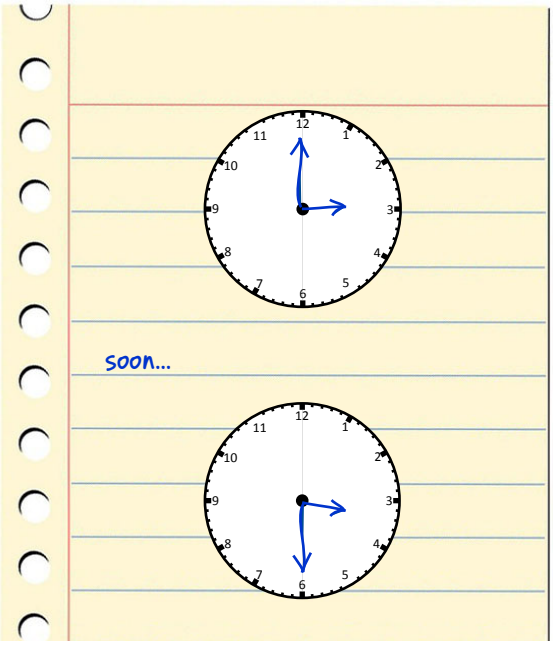

1. This is a game for two players.
   Spread out the word cards face down.
2. **Player 1:**
   Take a clock face. Draw on the hands at an o'clock time.
3. **Player 2:**
   Take a word card. Read it.
4. Together, work out a time that fits what the card tells you. Discuss this, for example, What time is soon after your time? 3:30.
5. Draw it on a clock face. This is your new time.
6. Take another card, for example, earlier.
   Together: work out a time that fits what the card tells you, for example, 2:00.
   BUT you may not draw a time you have already had!
7. Draw your agreed time on a clock face. This is your new time.
8. Keep playing like this until you have used all the cards if you can.
   You may get stuck! Discuss why you are stuck.

Turn the cards over and play again.

Which times are morning? Which are afternoon?
What makes it hard to use a card?

Challenge

Draw a time to start with and arrange the cards face up in an order where you know it will be possible to use them all, writing different times after each card.

© Hamilton Trust. Explore more Hamilton Trust Learning Materials at https://wrht.org.uk/hamilton

Investigation

Time challenge

soon	later	after	before
earlier	next	last thing	first thing

© Hamilton Trust. Explore more Hamilton Trust Learning Materials at https://wrht.org.uk/hamilton

Investigation

Time challenge

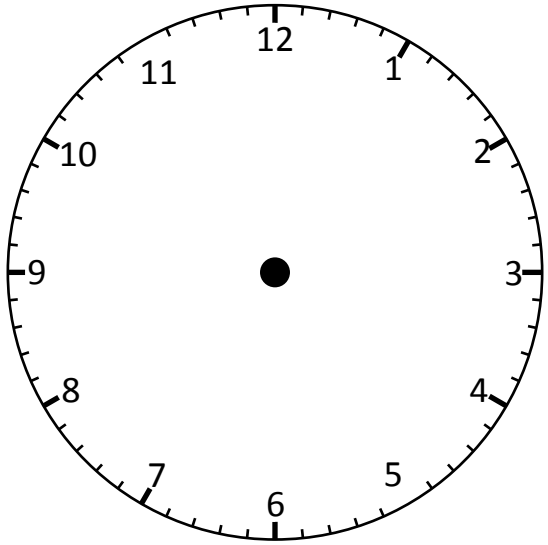

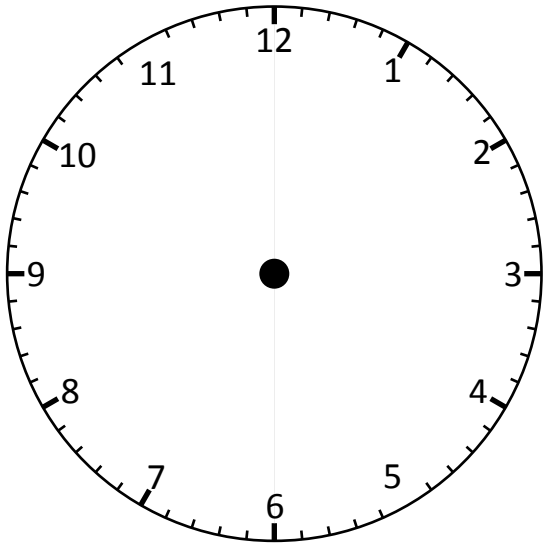

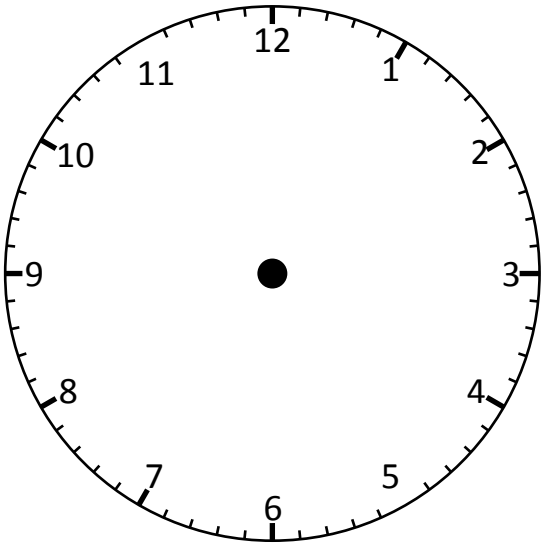

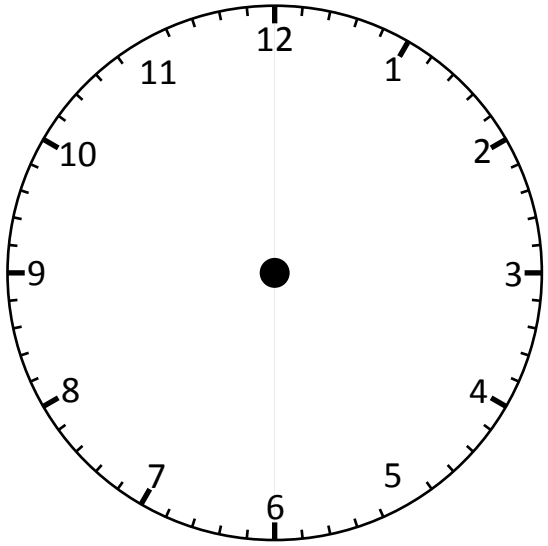

© Hamilton Trust. Explore more Hamilton Trust Learning Materials at https://wrht.org.uk/hamilton